LearningboxKids®

# Discovery SCIENCE

## LEVEL 2
## 2nd Semester

# Assessment Paper

Name : _____

Class : _____

# Science Level 2

(6 sections Total: 100 marks)

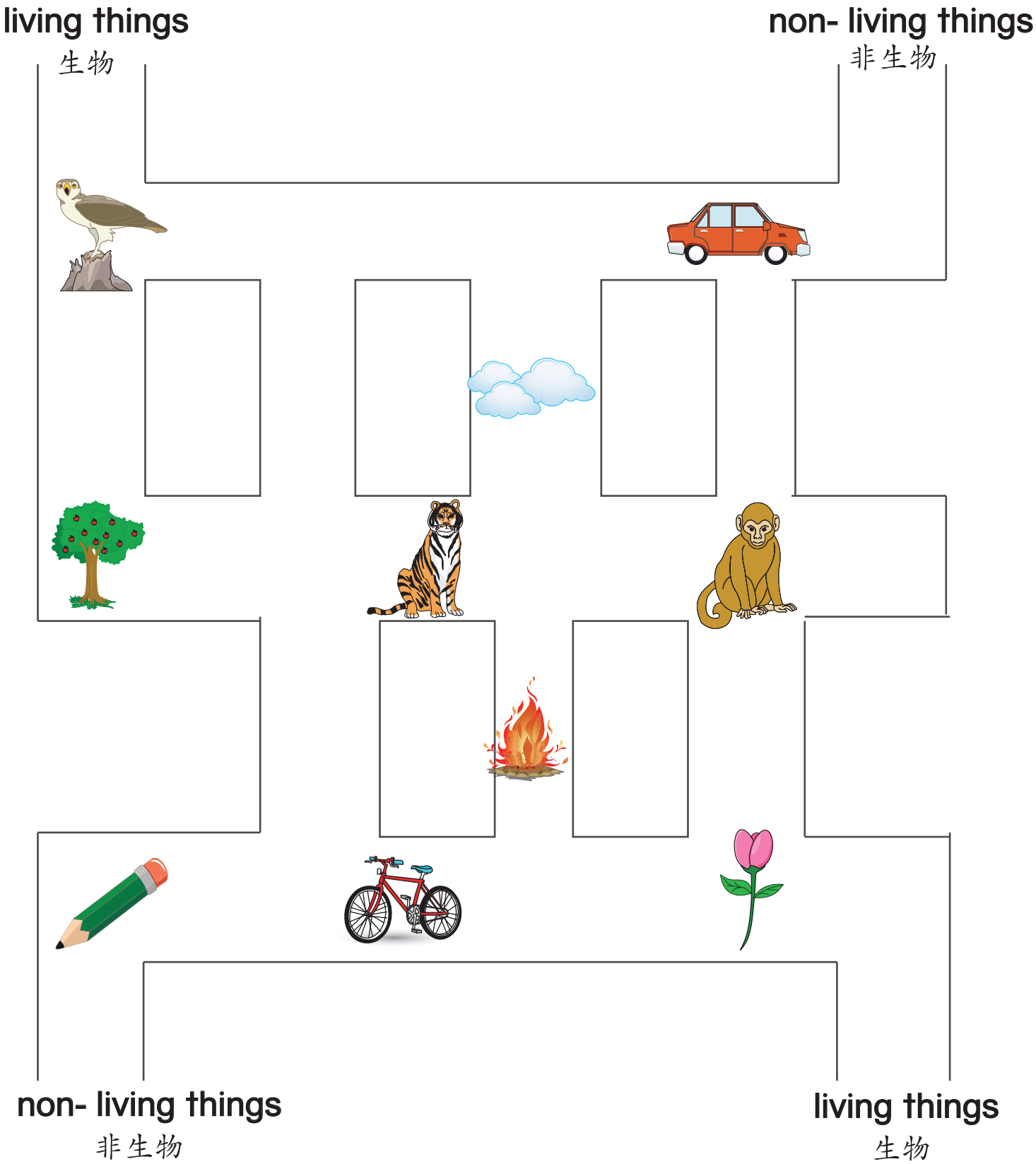

Section A. Draw two lines. (20%)
1. A line that connects living things.
2. A line that connects non-living things.

画出两条线。(20%)
1. 沿着生物的路线
2. 沿着非生物的路线

# Science Level 2

Section B.

Draw a line and match. ( 15% )

连一连。( 15% )

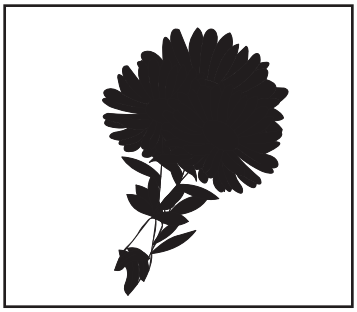

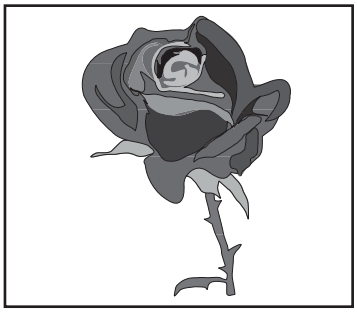

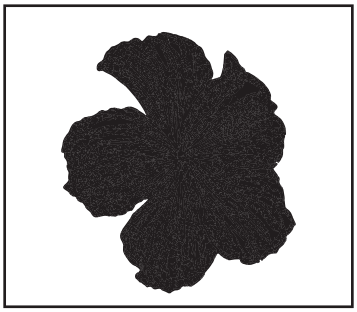

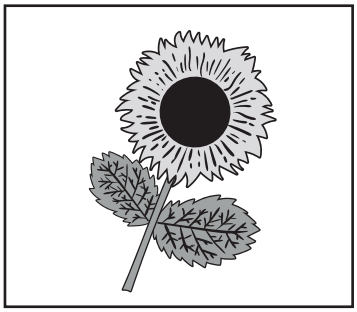

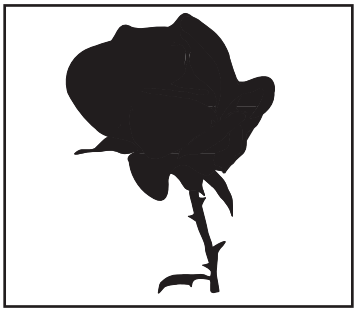

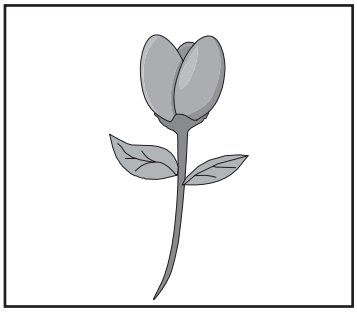

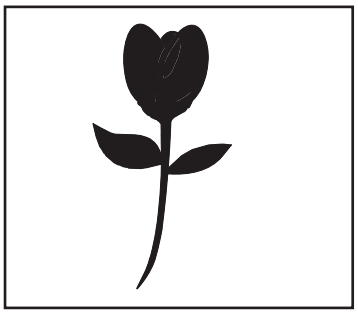

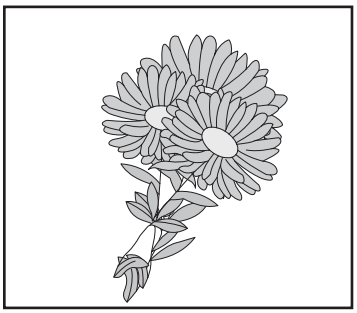

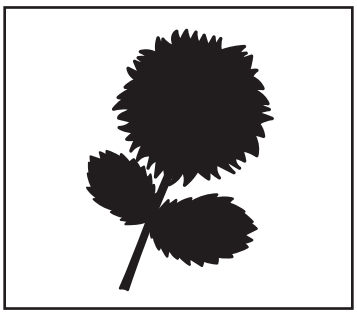

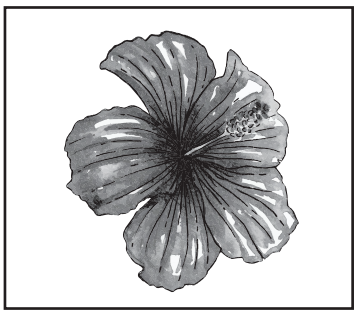

# Science Level 2

Section C.

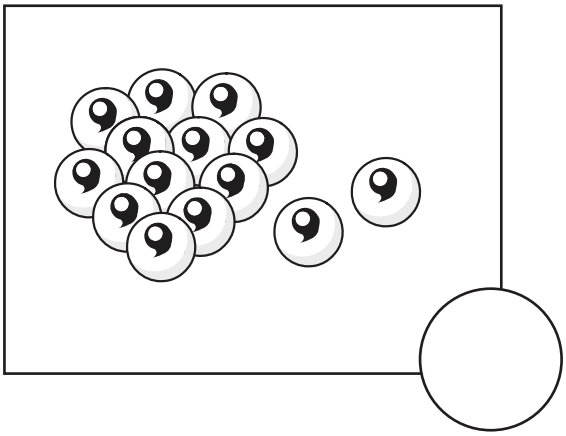

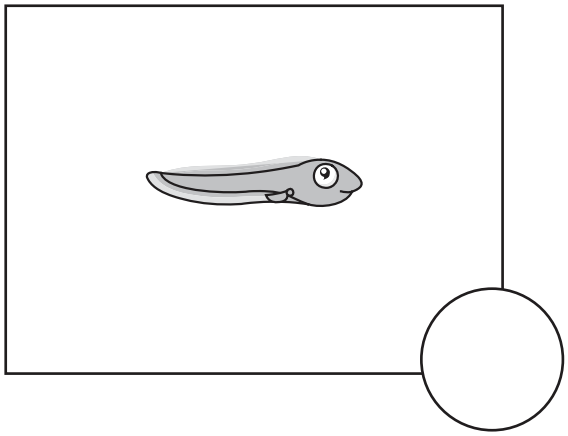

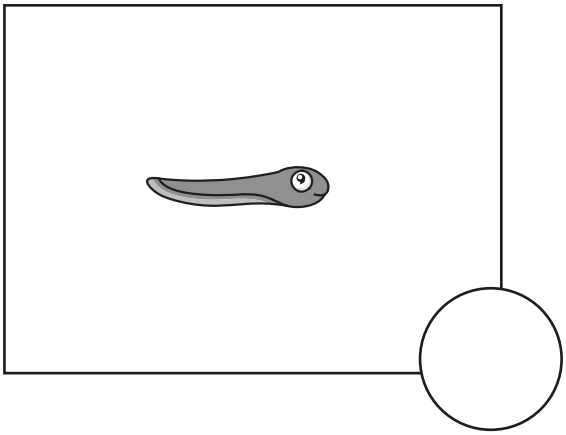

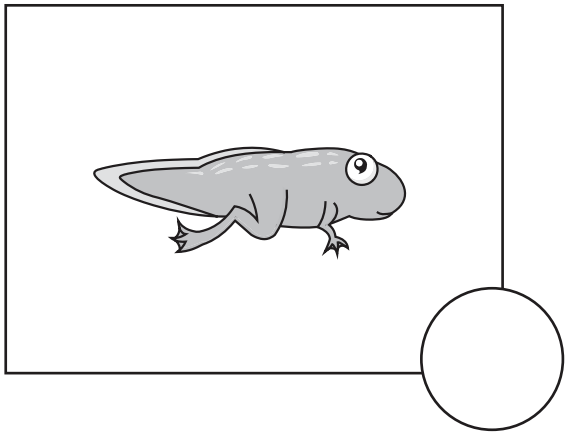

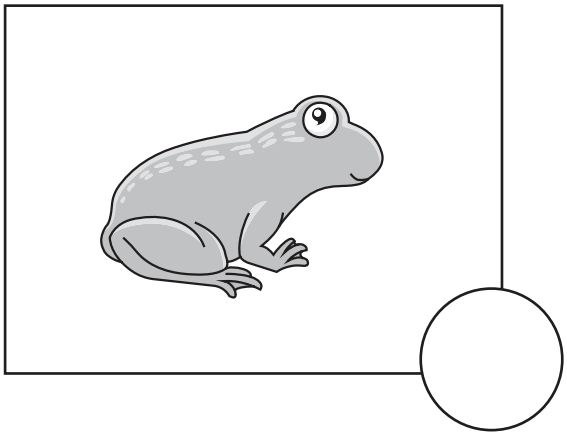

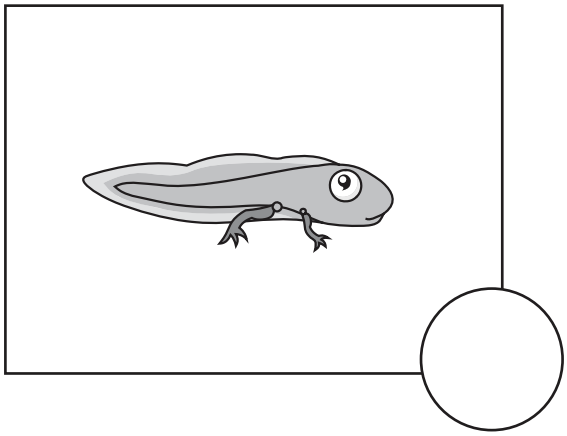

Number the life cycle of the frog. ( 18% )

填上青蛙生命循环的次序。( 18% )

# Science Level 2

Section D.
Circle the correct answer. ( 16% )
把正确的答案圈起来。( 16% )

| | |
|---|---|
| feather | 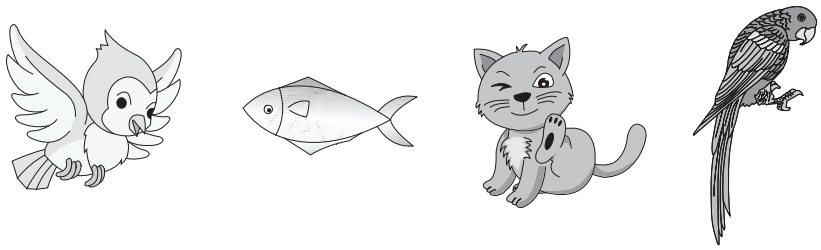 |

| | |
|---|---|
| tail | 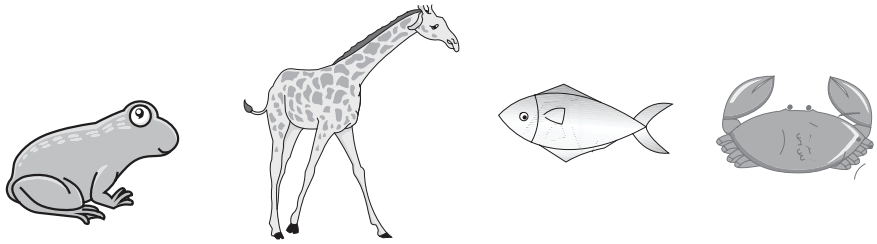 |

# Science Level 2

Section E.

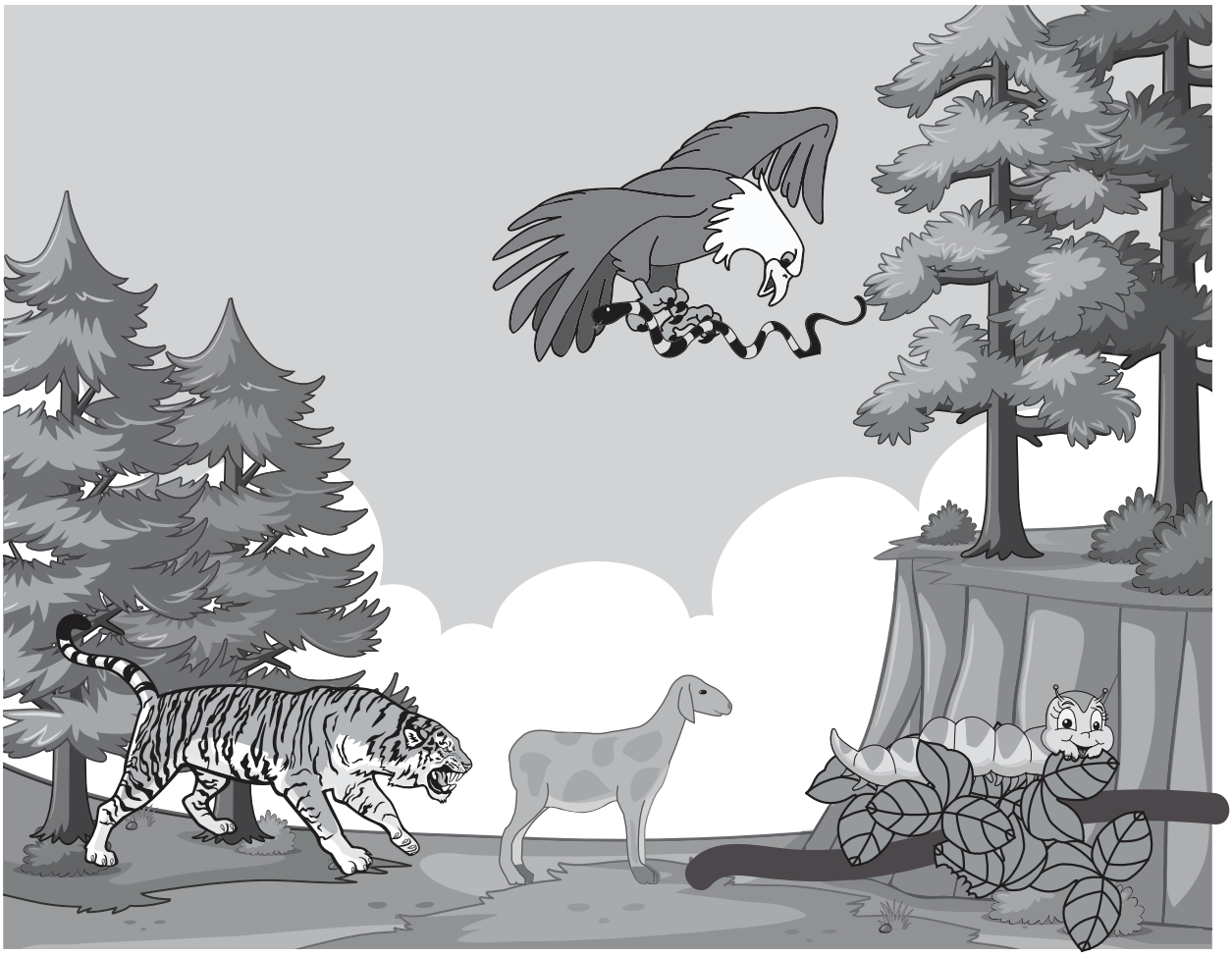

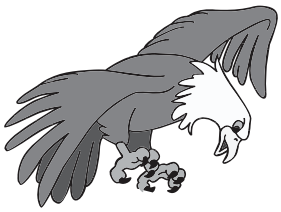

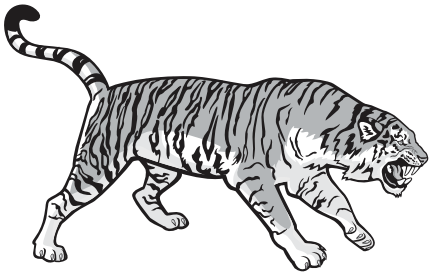

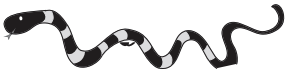

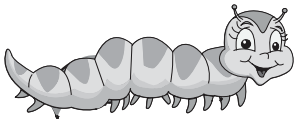

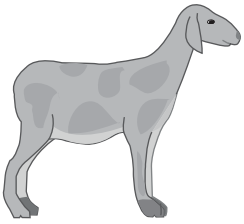

Look at the picture and circle the predator. ( 15% )

看一看图画，然后把捕食性动物圈起来。( 15% )

# Science Level 2

Section F.

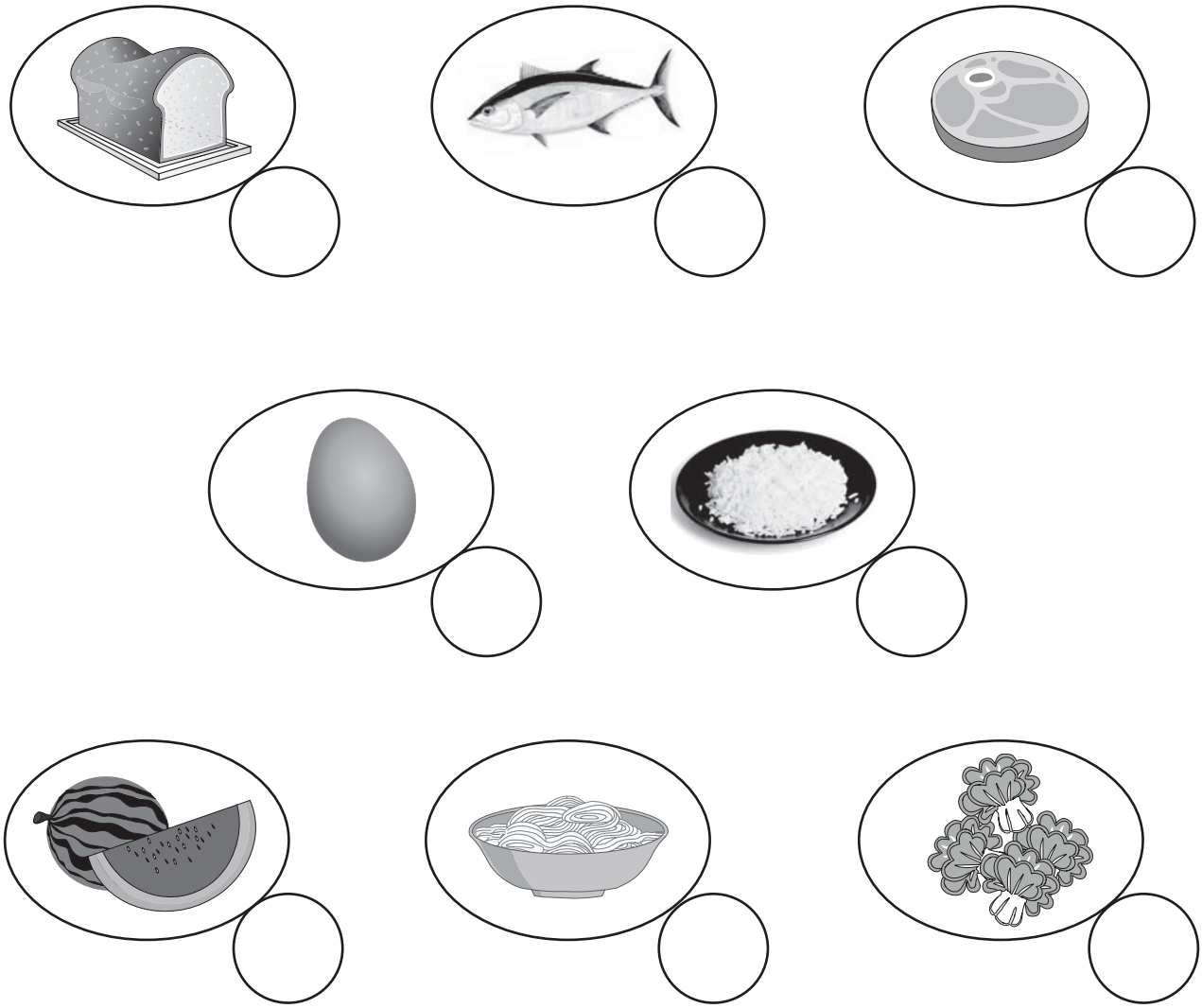

Look at the picture and write the alphabet in the blank. (16%)

看一看图画，然后把代表的英文字母填在空格里。 (16%)

| | |
|---|---|
| A | Protein 蛋白质 |
| B | Vitamin 维他命 |
| C | Carbohydrate 碳水化合物 |